Exercises 2 Function
Domain, codomain, range, graph

Objectives

- understand what a function is.
- be able to judge whether a given relation is a function.
- be able to determine the range of a given function.
- be able to determine values of a given function.

Problems

2.1 Which of the following relations are functions? Explain your answer.

a)

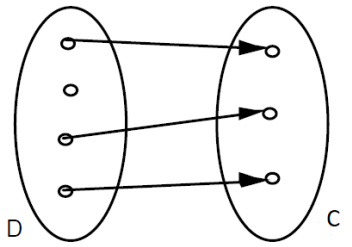

b)

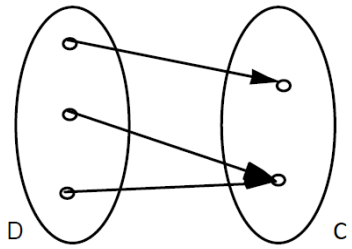

c)

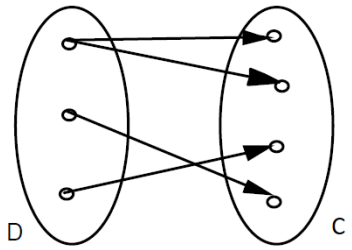

d)

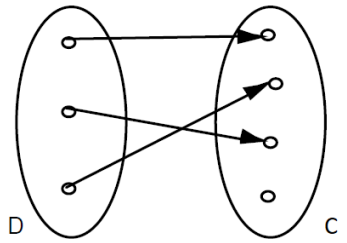

e) D = set of all courses in the FHGR Tourism bachelor programme
C = set of all FHGR lecturers
f: $D \to C$, $c \mapsto l = f(c)$ = lecturer of course c

f) $D = \{1993, 1994, \ldots, 2002, 2003\}$
C = set of all human beings aged between 20 and 30
$f: D \to C, y \mapsto p = f(y)$ = person who was born in the year y

g) D = set of all human beings aged between 20 and 30
$C = \{1993, 1994, \ldots, 2002, 2003\}$
$f: D \to C, p \mapsto y = f(p)$ = year of birth of person p

h) $f: \mathbb{R} \to \mathbb{R}, x \mapsto y = f(x) = x^2$

i) $f: \mathbb{R}^+ \to \mathbb{R}, x \mapsto y = f(x)$ = number whose square is x

Notice:
- $\mathbb{R}^+$ is the set of all positive real numbers, i.e. $\mathbb{R}^+ = \{x: x \in \mathbb{R} \text{ and } x > 0\}$.

j) $f: \mathbb{R} \to \mathbb{R}, t \mapsto b = f(t)$ = bank account balance at time t

2.2 Determine the range R of the functions below:

a) $D = \{\text{January, February, March, ..., December}\}$
$C = \{A, B, C, \ldots, Z\}$
$f: D \to C, m \mapsto l = f(m)$ = initial letter of month m

b) D = set of all neighbouring countries of Switzerland
C = set of all European cities
$c: D \to C, x \mapsto y = c(x)$ = capital of neighbouring country x

c) function f in problem 2.1 g)

d) function f in problem 2.1 h)

2.3 a) $f: \mathbb{R} \to \mathbb{R}, x \mapsto f(x) = x^3 - x$

Determine the following values:

i)	$f(1)$	ii)	$f(-2)$	iii)	$f(a)$
iv)	$f(b^2)$	v)	$f(a - b)$	vi)	$f(x^3 - x)$

b) $g: \mathbb{R} \setminus \{-1\} \to \mathbb{R}, x \mapsto g(x) = \frac{x^2}{x+1}$

Determine the following values:

i)	$g(2)$	ii)	$g(-3)$	iii)	$g(a)$
iv)	$g(b^2)$	v)	$g(a - b)$	vi)	$g\left(\frac{x^2}{x+1}\right)$

2.4 (see next page)

2.

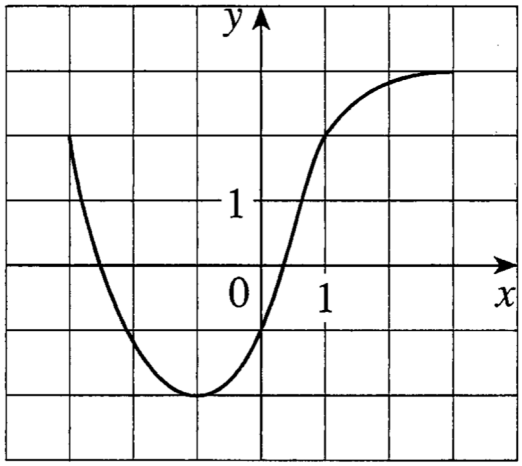

4 The graph of a function f ist given as follows:

a) State the value of f(-1).

b) Estimate the value of f(2).

c) For what values of x is f(x) = 2?

d) Estimate the values of x such that f(x) = 0.

e) State the domain D of f.

f) State the range R of f.

2.5 Decide which statements are true or false. Put a mark into the corresponding box.
In each problem a) to c), exactly one statement is true.

a) The range of the function f: $\{x: x \in \mathbb{R} \text{ and } x \geq 4\} \to \mathbb{R}$, $x \mapsto y = f(x) = \sqrt{x - 4}$, is the set ...

- ☐ ... $\{x: x \in \mathbb{R} \text{ and } x \geq 4\}$
- ☐ ... $\{y: y \in \mathbb{R} \text{ and } y \geq 4\}$
- ☐ ... $\mathbb{R}$
- ☐ ... $\mathbb{R}_0^+$

b) f cannot be a function if ...

- ☐ ... the domain of f is no number set.
- ☐ ... the codomain of f contains more elements than the domain of f.
- ☐ ... the domain of f contains more elements than the codomain of f.
- ☐ ... at least one element of the domain of f has more than one image.

c) If the range of a function contains as many elements as the domain, it can be concluded that …

- ☐ ... the range is the same set as the domain.
- ☐ ... the codomain contains as many elements as the domain.
- ☐ ... each element of the codomain is also an element of the range.
- ☐ ... no element of the range is associated to more than one element of the domain.